# TEST BANK

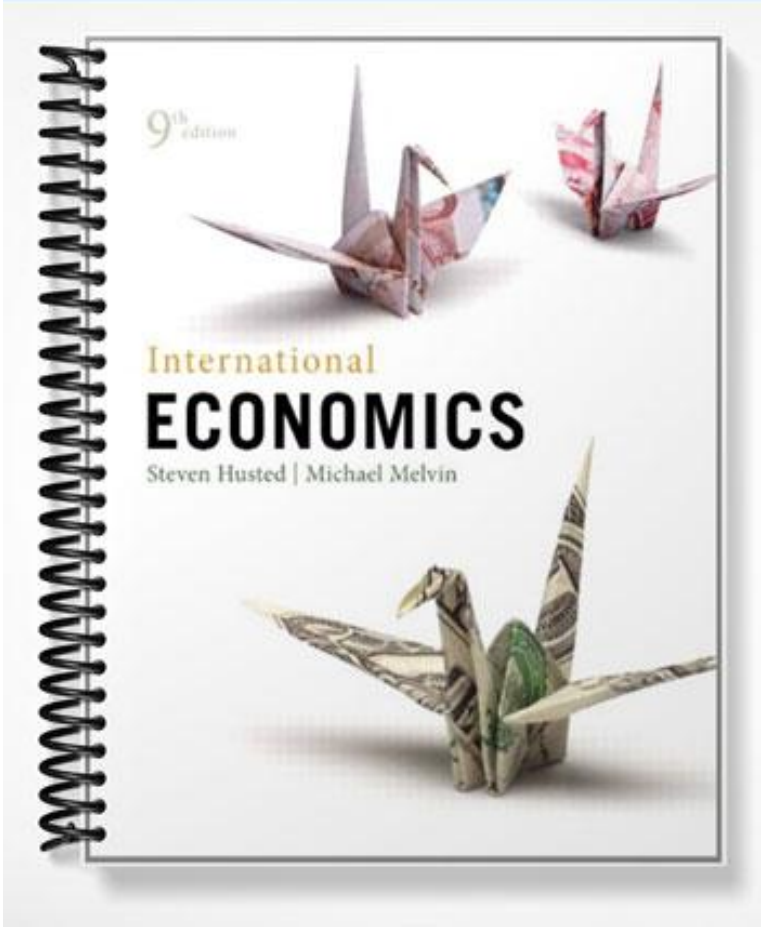
9th edition
International
ECONOMICS
Steven Husted | Michael Melvin

*International Economics, 9e* **(Husted/Melvin)**
**Chapter 2 Tools of Analysis for International Trade Models**

2.1 Multiple-Choice Questions

1) _____ analysis by economists refers to the attempt to answer questions such as what are the effects of a tax on production and consumption decisions.
A) Positive
B) Negative
C) Normative
D) Investigative
Answer: A

2) _____ analysis by economists refers to the attempt to answer questions such as should a tax be imposed.
A) Positive
B) Negative
C) Normative
D) Investigative
Answer: C

3) Economists use general equilibrium models of an economy to explain
A) consumption levels.
B) production levels.
C) relative prices.
D) All of the above.
Answer: D

4) If individuals have money illusion then they
A) think that money is worthless.
B) ignore the effects on their income or wealth of some price changes in the economy.
C) they base their production and consumption decisions on relative rather than absolute prices.
D) Both B and C.
Answer: B


Copyright © 2013 Pearson Education, Inc.\

Answer the question(s) below based on the following diagram.

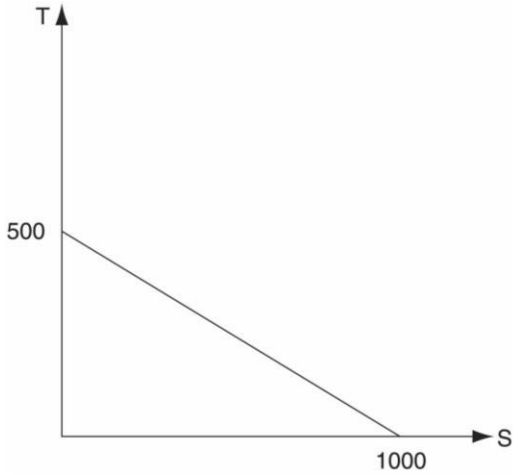


5) Refer to the figure above. The relative price of S (in terms of T) is
A) 2.
B) 1/2.
C) 500.
D) 1000.
Answer: B

6) Refer to the figure above. The relative price of T (in terms of S) is
A) 2.
B) 1/2.
C) 500.
D) 1000.
Answer: A

7) Refer to the figure above. If the relative price of S were to increase, then the price line would
A) shift out in a parallel fashion.
B) shift in in a parallel fashion.
C) become steeper.
D) become flatter.
Answer: C

8) Refer to the figure above. If the relative price of T were to increase, then the price line would
A) shift out in a parallel fashion.
B) shift in a parallel fashion.
C) become steeper.
D) become flatter.
Answer: D


Copyright © 2013 Pearson Education, Inc.\

9) If a country has a bowed out (concave to the origin) production possibility frontier, then production is said to be subject to
A) constant opportunity costs.
B) decreasing opportunity costs.
C) first increasing and then decreasing opportunity costs.
D) increasing opportunity costs.
Answer: D

10) If a country has a straight (downward sloping) production possibilities frontier, then production is said to be subject to
A) constant opportunity costs.
B) decreasing opportunity costs.
C) first increasing and then decreasing opportunity costs.
D) increasing opportunity costs.
Answer: A

11) Indifference curves are downward sloping because
A) when some of one good is taken away the consumer must be compensated with more of the other.
B) higher prices mean less quantity demanded.
C) higher indifference curves mean higher utility.
D) Both A and B.
Answer: A

12) An indifference curve
A) is a locus of bundles of goods such that each good in every bundle yields equal satisfaction.
B) is a locus of bundles of goods such that the consumer is indifferent between each good in every bundle.
C) is a locus of bundles of goods such that the consumer is indifferent between each of the bundles.
D) All of the above.
Answer: C

13) Using community indifference curves to reflect tastes of the community
A) is a simple extension of indifference curve analysis because people are so different.
B) cannot usually be done because the community may have inconsistent tastes even though its residents do not.
C) is a simple extension of indifference curve analysis if people are all alike.
D) Both B and C.
Answer: D

14) In autarky, when a community maximizes its standard of living, its consumption point is
A) below the production possibility frontier.
B) on the production possibility frontier.
C) above the production possibility frontier.
D) can't tell without more information.
Answer: B


Copyright © 2013 Pearson Education, Inc.\

15) In autarky equilibrium,
A) production equals consumption.
B) exports equal imports.
C) there is no international trade.
D) All of the above.
Answer: D

16) In autarky, when a community maximizes its standard of living, its production point is
A) below the production possibility frontier.
B) on the production possibility frontier.
C) above the production possibility frontier.
D) Can't tell without more information.
Answer: B

Answer the question(s) below based on the following diagram.

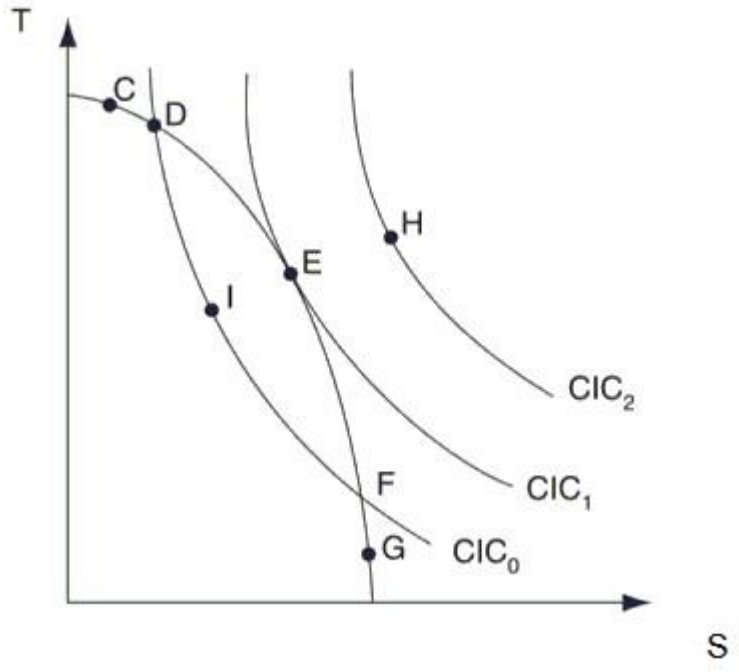


17) Refer to the figure above. In autarky, the economy would be in general equilibrium at point
A) I.
B) D.
C) E.
D) F.
Answer: C


Copyright © 2013 Pearson Education, Inc.\

18) Refer to the figure above. If tastes were to change so that S became more preferred relative to T, then, in autarky, production and consumption would move from their initial equilibrium to a point such as
A) C.
B) D.
C) E.
D) F.
Answer: D

19) Refer to the figure above. Which of the following is true?
A) The relative price of S is higher at G than at D.
B) The relative price of T is higher at C than at F.
C) A move from C to D would raise community satisfaction.
D) All of the above are true.
Answer: D

20) Refer to the figure above. Which of the following is true?
A) Demand plays no role in price setting in this model.
B) Given autarky prices, GDP is maximized by producing at point E.
C) So long as the country is on its production possibility frontier, GDP is maximized.
D) Both A and C are true.
Answer: B

21) Refer to the figure above. In autarky equilibrium, the relative price is given by the slope of the production possibility frontier at point
A) D.
B) E.
C) F.
D) Can't answer without more information.
Answer: B

22) Real GDP changes when
A) all prices change by the same proportion, but all outputs remain constant.
B) some but not all prices change, but outputs remain constant.
C) some outputs change, but prices remain constant.
D) Both B and C.
Answer: D

23) If the autarky price of S were lower in country A than in country B, then if trade were allowed
A) A would likely export S to B.
B) A would likely import S from B.
C) neither country would want to trade.
D) None of the above.
Answer: A


Copyright © 2013 Pearson Education, Inc.\

24) If the autarky price of S (in terms of T) were lower in country A than in country B,
A) A has a comparative advantage in S.
B) B has a comparative advantage in T.
C) A has a comparative disadvantage in T.
D) All of the above.
Answer: D

25) If a country is subject to increasing opportunity costs, its national supply curve (i.e. the locus of national output levels of S at various relative prices of S) will have a _____ slope.
A) flat
B) positive
C) negative
D) bowed out
Answer: B

26) If the relative price of S in terms of T is 2 and S has a nominal price of $1, then the nominal price of T is
A) $2.
B) 50 cents.
C) 1/2 S.
D) Need more information to answer.
Answer: B

27) If the relative price of S in terms of T is 2 and S has a nominal price of $1, then the relative price of T is
A) $2.
B) 50 cents.
C) 1/2 S.
D) Need more information to answer.
Answer: C

28) A diagram that shows the maximum amount of one type of good that can be produced in an economy, given the production of the other is known as
A) an indifference curve.
B) the tradeoff schedule.
C) the production possibility frontier.
D) the balance of trade.
Answer: C

29) Which of the following is a Nobel Prize winning economist who argued that theories should be tested based on the validity of their predictions?
A) Milton Friedman.
B) Ben Bernanke.
C) Alan Greenspan.
D) Larry Summers.
Answer: A


Copyright © 2013 Pearson Education, Inc.\

30) A situation in which a country does not take part in international trade is known as
A) autarky.
B) openness neglect.
C) indifference tradeoff.
D) protectionist point.
Answer: A

2.2 True or False Questions

1) If individuals have money illusion, they react to changes in certain prices without regard to simultaneous changes in other prices.
Answer: TRUE

2) If an economy is characterized by increasing opportunity costs, increasing the production of S by constant amounts results in a constant decrease in the production of T.
Answer: FALSE

3) Production under increasing opportunity costs can result from the two industries using factors of production in different combinations.
Answer: TRUE

4) The absolute value of the slope of the production possibilities frontier at the production point provides a measure of both the relative price of S in terms of T and the opportunity cost of producing one more units of S calculated in terms of output of T foregone.
Answer: TRUE

5) Indifference curves intersect at the point of utility maximization.
Answer: FALSE

6) General equilibrium occurs in autarky at the point where the community indifference curve intersects the production possibilities frontier.
Answer: FALSE

7) Per capita real GDP levels provide one possible measure of a country's standard of living.
Answer: TRUE

8) If country A produces S at a lower relative price than country B, A is said to have a comparative advantage in S.
Answer: TRUE

9) If the relative price of S were to rise, then an individual's indifference curve would rotate toward the T axis.
Answer: FALSE


Copyright © 2013 Pearson Education, Inc.\

10) If a country were to experience an increase in its factors of production, its production possibilities frontier would shift outward.
Answer: TRUE

11) As of 2009, most countries in the world live in autarky.
Answer: FALSE

12) An indifference curve represents the collection of goods and services that an individual has no desire to consume.
Answer: FALSE

13) Normative analysis involves value judgments.
Answer: TRUE

2.3 Essay Questions

1) Explain why indifference curves have the following properties:
(a) downward slope
(b) convex to the origin
(c) higher curves reflect higher utility
(d) non-intersecting

Answer: (a) Compensation required for the loss of any one good from the bundle
(b) Bundles with balanced quantities are preferred
(c) More is preferred to less
(d) Maintenance of transitivity of preferences


Copyright © 2013 Pearson Education, Inc.\

2) Use a diagram to describe how general equilibrium is reached when a country is subject to increasing opportunity costs. In your answer,

(a) find and label the country's equilibrium production and consumption points and the relative price of S at equilibrium.

(b) explain carefully how the economy would move to equilibrium if it were not initially in equilibrium.

Answer:

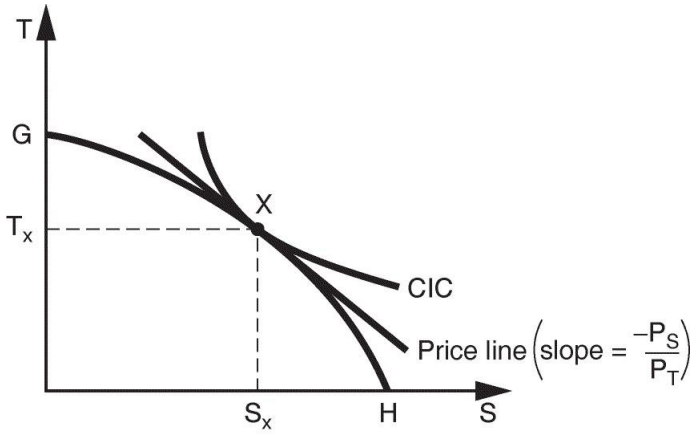


(a) See figure above. X is the country's production and consumption points. The relative price of S is represented by the slope of the price line.

(b) If the economy were at a point above (below) its equilibrium, there would be an excess supply of (demand for) T. This would lead to a fall (rise) in the relative price of T and a movement toward equilibrium.

3) Use national demand and supply curves to show

(a) the incentives for trade to begin between nations.

(b) the effect on the likely pattern of trade of a change in technology in A that causes A's national supply curve to shift out.

(c) the effect on the likely pattern of trade of a change in tastes in B in favor of good S.

Answer: (a) Trade is likely to occur along the lines of comparative advantage.

(b) An increase in supply of S in A will cause A to export more S (import less S).

(c) An increase in demand for S in B will cause B to import more S (export less S).

4) Explain the relationship between relative prices and the slope of a country's production possibilities frontier.

Answer: Under perfect competition, the two slopes will be equal. This insures that production occurs at the point where price equals marginal cost.

5) What is the difference between positive and normative analysis?

Answer: Positive analysis refers to the attempt to answer descriptive questions, focusing on economic behavior without making recommendations about what is or ought to be. On the other hand, normative analysis makes value judgments regarding what is or should be.



Copyright © 2013 Pearson Education, Inc.\