TEST BANK

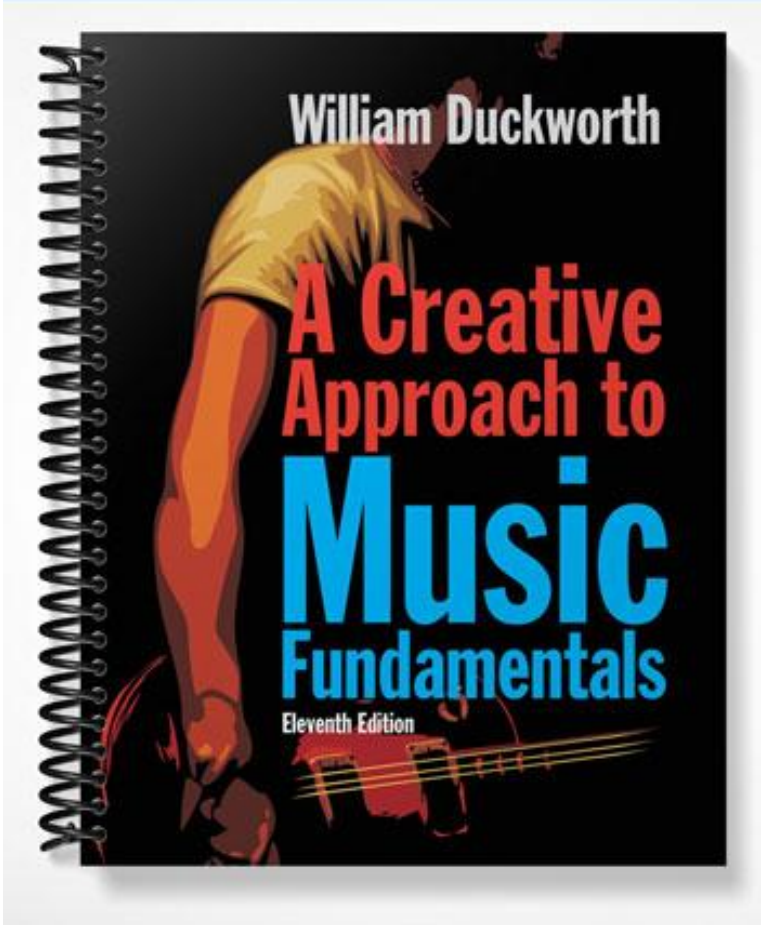
William Duckworth
A Creative Approach to
Music
Fundamentals
Eleventh Edition

CHAPTER 2—THE KEYBOARD

MULTIPLE CHOICE

1.

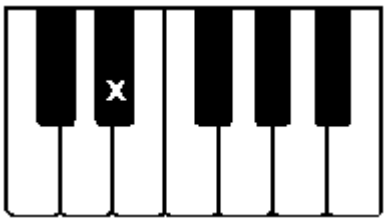

What is a possible letter name of the note marked with an "x"?

a. C#
b. D#
c. D
d. F
e. G

ANS: B PTS: 1

2.

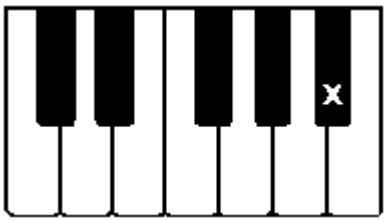

What is the letter name of the note one half step above the note marked with an "x"?

a. Ab
b. A
c. C
d. Bbb
e. B

ANS: E PTS: 1

3.

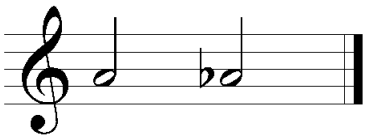

The notes in this image depict:

a. a diatonic half step from A to Ab
b. a chromatic half step from A to Ab
c. a diatonic half step from C to Cb
d. a chromatic half step from C to Cb
e. a chromatic half step from A to A#

ANS: B PTS: 1

4.

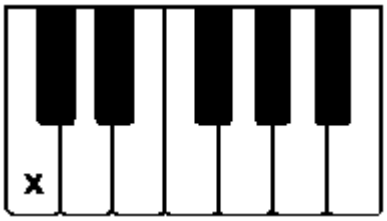

What is a possible letter name of the note marked with an "x"?

a. Cb
b. B
c. C
d. F
e. G

ANS: C PTS: 1

5.

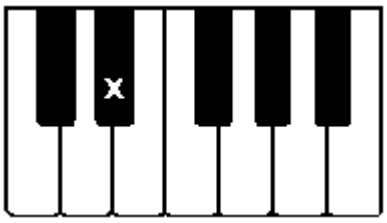

What is the letter name of the note one half step above the note marked with an "x"?

a. E
b. E#
c. F
d. D
e. Db

ANS: A PTS: 1

6.

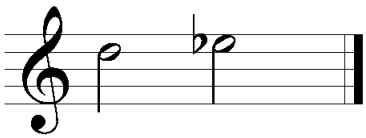

The notes in this image depict:

a. a diatonic half step from F to Gb
b. a chromatic half step from F to Gb
c. a chromatic half step from D to Eb
d. a diatonic half step from D to Eb
e. a diatonic half step from D to E#

ANS: D PTS: 1

7.

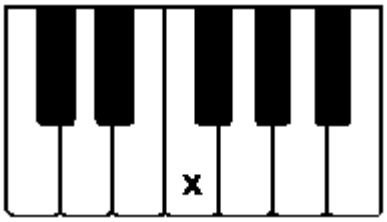

What is a possible letter name of the note marked with an "x"?

a. G
b. F
c. A
d. Gb
e. F#

ANS: B PTS: 1

8.

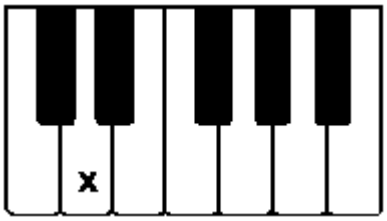

What is the letter name of the note one half step below the note marked with an "x"?

a. D
b. D#
c. Eb
d. E
e. Db

ANS: E PTS: 1

9.

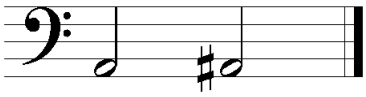

The notes in this image depict:

a. a chromatic half step from A to Ab
b. a chromatic half step from F to F#
c. a diatonic half step from A to A#
d. a chromatic half step from A to A#
e. a diatonic half step from F to F#

ANS: D PTS: 1

10.

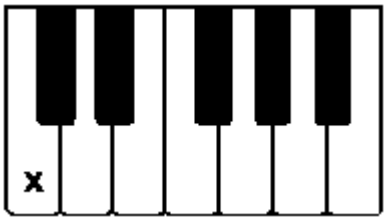

What is the letter name of the note one whole step above the note marked with an "x"?

a. C
b. Bb
c. B
d. D
e. C#

ANS: D PTS: 1

11.

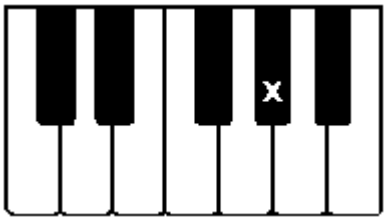

What is a possible letter name of the note marked with an "x"?

a. A
b. C
c. Ab
d. Bb
e. B

ANS: C PTS: 1

12.

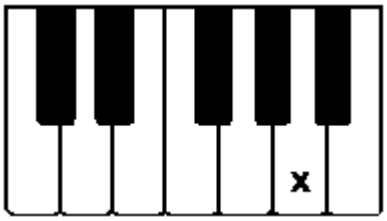

What is the letter name of the note one whole step below the note marked with an "x"?

a. B
b. C
c. G
d. F
e. Ab

ANS: C PTS: 1

13.

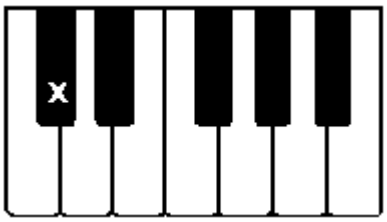

What is a possible letter name of the note marked with an "x"?

a. Db
b. D

c. C
d. B
e. Eb

ANS: A PTS: 1

14.

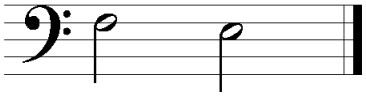

The notes in this image depict:

a. a diatonic half step from F to E
b. a chromatic half step from F to E
c. a diatonic whole step from F to E
d. a chromatic half step from D to C
e. a diatonic half step from D to C

ANS: A PTS: 1

15.

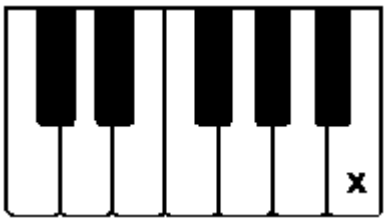

What is the letter name of the note one half step below the note marked with an "x"?

a. A
b. B
c. C
d. Bb
e. D

ANS: D PTS: 1

16.

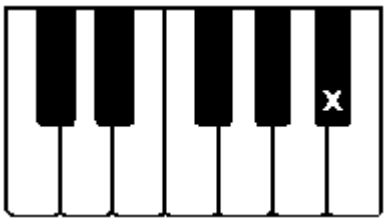

What is a possible letter name of the note marked with an "x"?

a. Ab
b. Gb
c. B#
d. Bb
e. C

ANS: D PTS: 1

17.

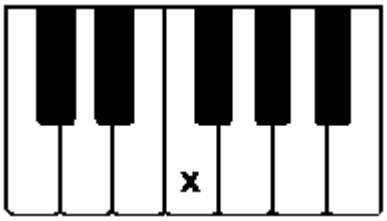

What is the letter name of the note one whole step below the note marked with an "x"?

a. F#
b. E
c. G
d. F
e. Eb

ANS: E PTS: 1

18.

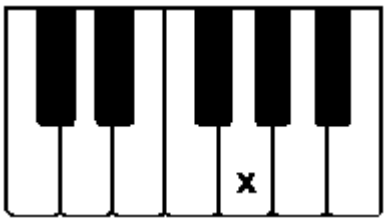

What is a possible letter name of the note marked with an "x"?

a. G
b. F
c. C
d. A
e. B

ANS: A PTS: 1

19.

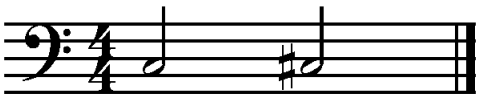

The notes in this image depict:

a. a diatonic half step from C to C#
b. a chromatic half step A to A#
c. a diatonic half step from A to A#
d. a chromatic half step from C to C#
e. a diatonic half step from C to Cb

ANS: D PTS: 1

20.

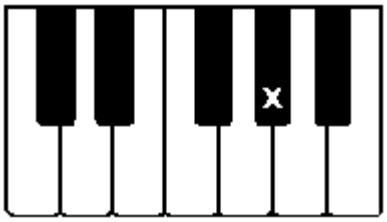

What is the letter name of the note one half step above the note marked with an "x"?

a. A
b. Ab
c. G#
d. G
e. Gb

ANS: A PTS: 1